OCR
Oxford Cambridge and RSA

H

Tuesday 14 June 2016 – Morning

GCSE METHODS IN MATHEMATICS

B391/02 Methods in Mathematics 1 (Higher Tier)

Candidates answer on the Question Paper.

OCR supplied materials:
None

Other materials required:
- Geometrical instruments
- Tracing paper (optional)

Duration: 1 hour 15 minutes

Candidate forename		Candidate surname	

Centre number						Candidate number				

INSTRUCTIONS TO CANDIDATES

- Write your name, centre number and candidate number in the boxes above. Please write clearly and in capital letters.
- Use black ink. HB pencil may be used for graphs and diagrams only.
- Answer **all** the questions.
- Read each question carefully. Make sure you know what you have to do before starting your answer.
- Write your answer to each question in the space provided. Additional paper may be used if necessary but you must clearly show your candidate number, centre number and question number(s).
- Do **not** write in the bar codes.

INFORMATION FOR CANDIDATES

- The number of marks is given in brackets **[ ]** at the end of each question or part question.
- Quality of written communication will be assessed in questions marked with an asterisk (*).
- The total number of marks for this paper is **60**.
- This document consists of **12** pages. Any blank pages are indicated.

WARNING
No calculator can be used for this paper

© OCR 2016 [H/600/3681]
DC (RW/SG) 125148/1
OCR is an exempt Charity

Formulae Sheet: Higher Tier

Area of trapezium $= \frac{1}{2}(a + b)h$

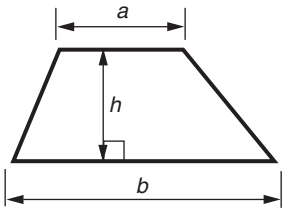

Volume of prism = (area of cross-section) × length

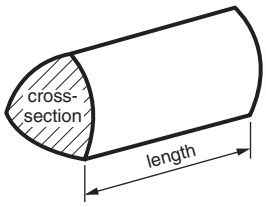

In any triangle *ABC*

Sine rule $\dfrac{a}{\sin A} = \dfrac{b}{\sin B} = \dfrac{c}{\sin C}$

Cosine rule $a^2 = b^2 + c^2 - 2bc\cos A$

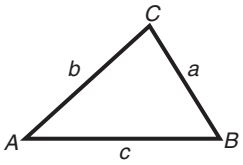

Area of triangle $= \frac{1}{2}ab\sin C$

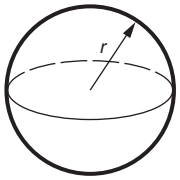

Volume of sphere $= \frac{4}{3}\pi r^3$

Surface area of sphere $= 4\pi r^2$

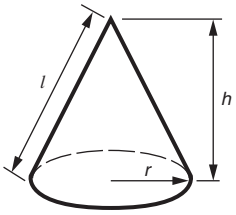

Volume of cone $= \frac{1}{3}\pi r^2 h$

Curved surface area of cone $= \pi r l$

The Quadratic Equation

The solutions of $ax^2 + bx + c = 0$,
where $a \neq 0$, are given by

$$x = \frac{-b \pm \sqrt{(b^2 - 4ac)}}{2a}$$

PLEASE DO NOT WRITE ON THIS PAGE

© OCR 2016

Answer **all** the questions.

1 **(a)** Find the smallest and largest fractions in this list.

$\frac{3}{5}$ $\frac{7}{4}$ $\frac{4}{7}$ $\frac{2}{3}$ $\frac{1}{2}$

(a) smallest .....

largest ..... **[2]**

(b) Find the smallest and largest values in this list.

0.7 $\sqrt{0.7}$ 0.68 0.7^2 $\frac{1}{0.7}$

(b) smallest .....

largest ..... **[2]**

2

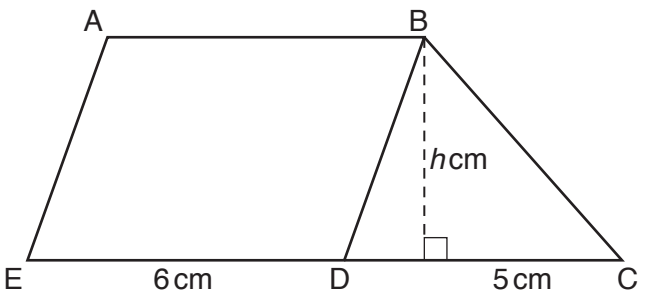

ABDE is a parallelogram. EDC is a straight line.
ED = 6 cm and DC = 5 cm.
The height of the shape ABCDE is *h* cm.

Not to scale

The total area of the shape ABCDE is 34 cm^2.

Find *h*.

h = ... **[3]**

© OCR 2016

3

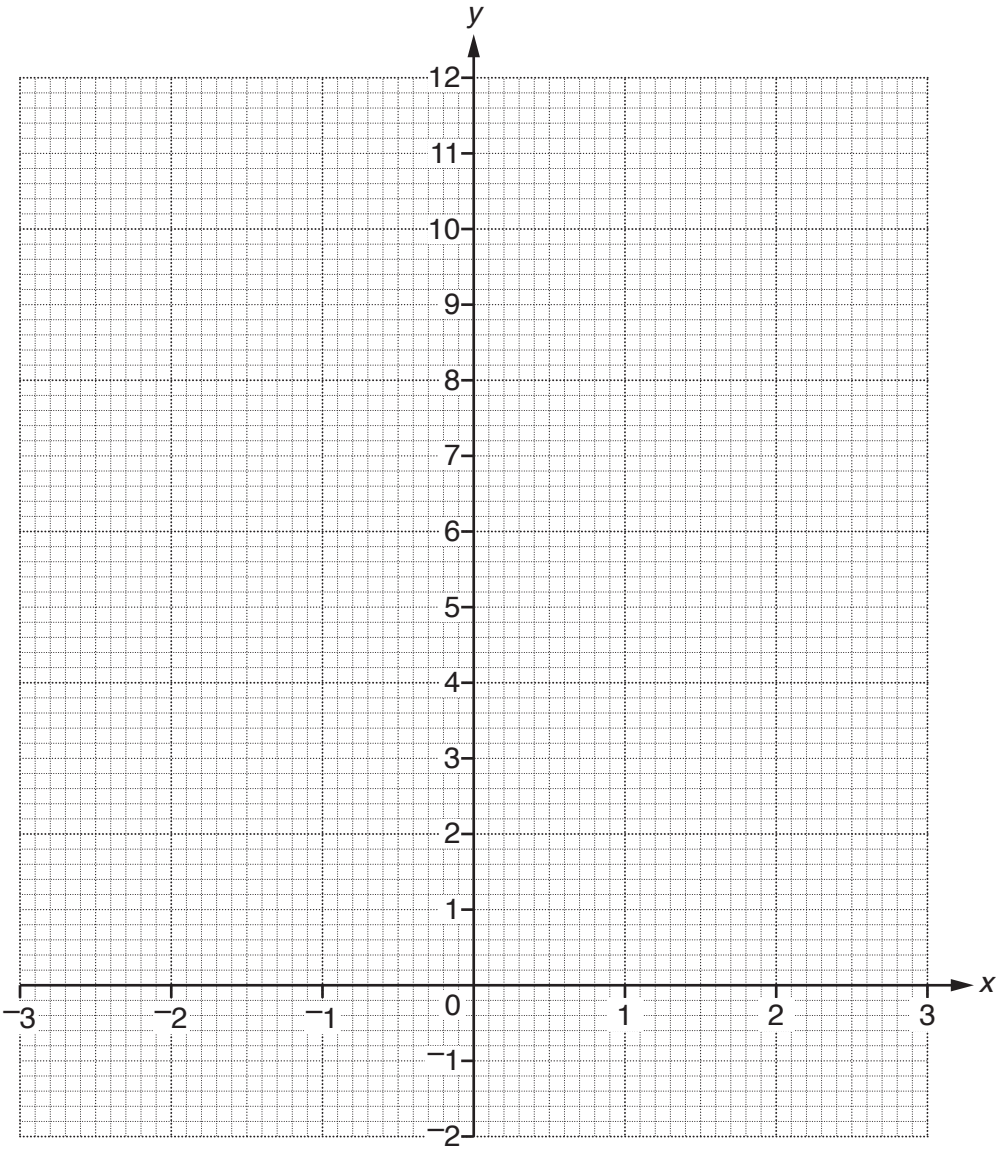

(a) On the grid, plot the graph of $y = 5 + 2x$ for values of x between $^{-}3$ and 3.

[3]

(b) The point $(a, 6)$ lies on the line $y = 5 + 2x$.

Find the value of a.

(b) $a =$ ..... **[1]**

© OCR 2016

4 **(a)** Work out.

(i) 0.3×0.2

(a)(i) ..... **[1]**

(ii) $\dfrac{4}{0.2}$

(ii) ..... **[1]**

(b) Work these out.
Give your answers as mixed numbers.

(i) $\dfrac{2}{3} + \dfrac{4}{5}$

(b)(i) ..... **[2]**

(ii) $1\dfrac{1}{2} \times \dfrac{3}{4}$

(ii) ..... **[2]**

© OCR 2016

5

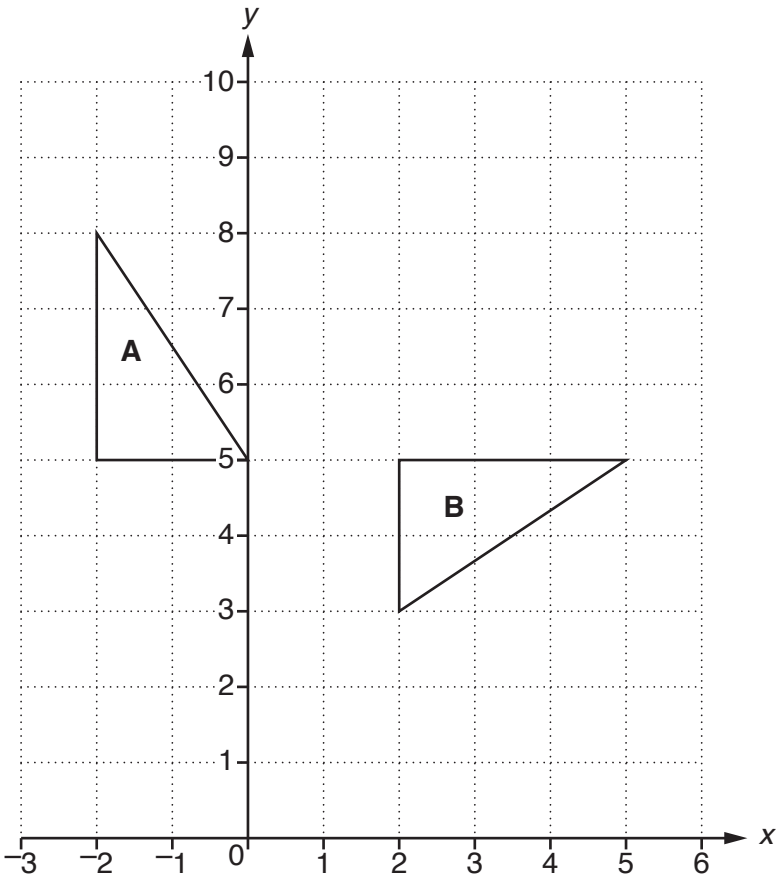

Describe fully the **single** transformation that maps triangle **A** onto triangle **B**.

.....

..... **[3]**

© OCR 2016

6* Ian went by car to visit relatives.
Here is some information about his journey there and back.

- Total distance: 261.5 miles
- Diesel consumption: 51.2 miles per gallon
- Time for outward journey: 1 hour 55 minutes
- Time for homeward journey: 2 hours 25 minutes
- Cost of diesel: £1.22 per litre
- 1 gallon: approximately 4.6 litres

Estimate the total cost of diesel for the whole journey.

.....

.....

.....

.....

.....

.....

.....

.....

.....

.....

.....

£ ..... **[4]**

© OCR 2016

7

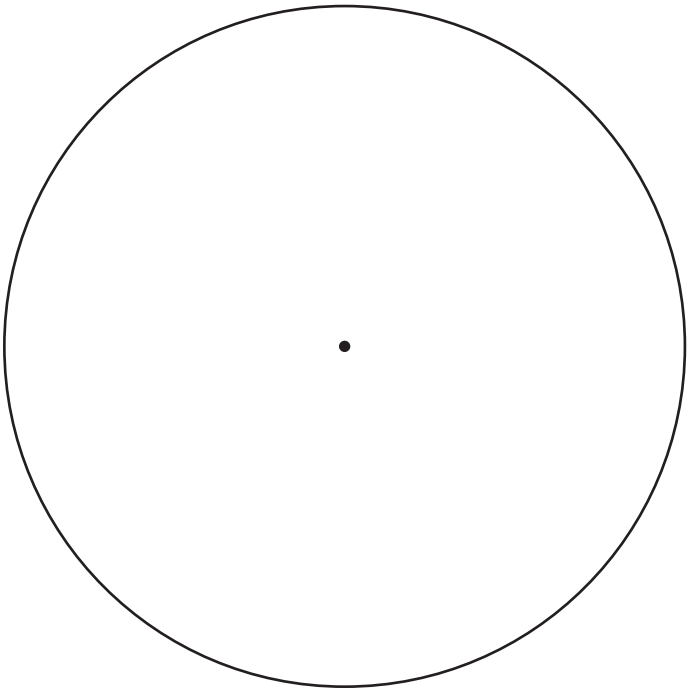

Draw accurately a regular pentagon so that all its vertices are on this circle.

[3]

8 **(a)** Complete these statements.

(i) $16 = 2^{\square}$ **[1]**

(ii) $\dfrac{3^2 \times 3^6}{3^3} = 3^{\square}$ **[2]**

(b) Find the value of

(i) 5^0,

(b)(i) ..... **[1]**

(ii) 10^{-2}.

(ii) ..... **[1]**

© OCR 2016

9 **(a)** Put one pair of brackets in this statement to make it correct.

$$5a - 3a - 2 + 5 = 2a - 7$$

[1]

(b) Put a sign (+ or –) in each space to make this statement correct.

$$5b \text{ ..... } (4 \text{ ..... } 3b) \text{ ..... } 7 = 2b - 11$$

[2]

(c) Put a positive integer in each space to make this statement correct.

$$4c + \text{.....} (3c + \text{.....}) - 2(c + \text{.....}) = 11c - 16$$

[2]

10 Hanif and Sarah are playing 'Think of a number'.

(a) Hanif makes these statements about his number.

- It has two digits.
- It is both a square number and a cube number.

What is Hanif's number?

(a) ..... **[2]**

(b) Sarah makes these statements about her number.

- It is less than 100.
- It has only two prime factors, 2 and 5.
- It is 1 more than a prime number.
- It is 1 less than a square number.

What is Sarah's number?

(b) ..... **[3]**

© OCR 2016

11

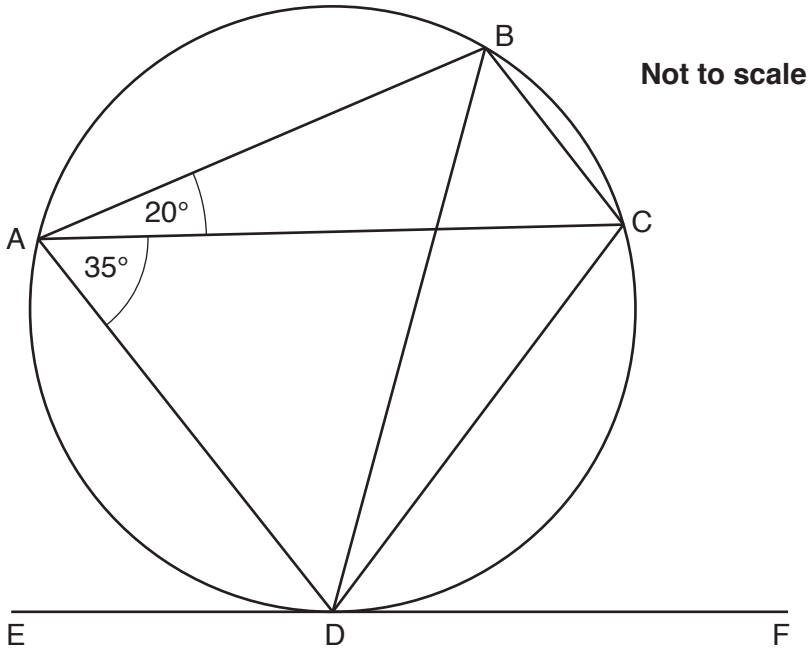

A, B, C and D are points on the circle.
EDF is a tangent to the circle at D.
Angle CAD = 35° and angle BAC = 20°

Find the size of each of these angles, giving your reasons.

(a) Angle BCD

..... because .....

..... **[2]**

(b) Angle CDF

..... because .....

..... **[2]**

© OCR 2016

12

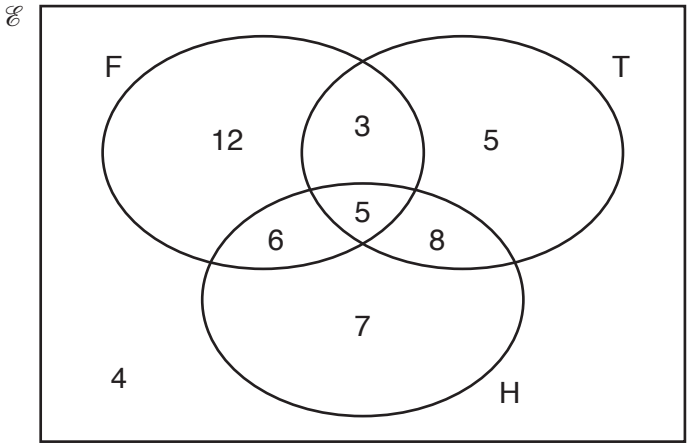

The Venn diagram shows the number of people playing football (F), hockey (H) and tennis (T) in a group of 50 people.

(a) What is the probability that a person chosen at random from the group of 50 people

(i) plays none of the three sports,

(a)(i) ..... **[1]**

(ii) is a member of the set $(F \cup T) \cap H'$?

(ii) ..... **[2]**

(b) **(i)** Two people are chosen at random from the group of 50.

What is the probability that both of them play all three sports?

(b)(i) ..... **[2]**

(ii) Two people are chosen at random from those who play tennis.

What is the probability that one of them also plays football but not hockey and the other also plays hockey but not football?

(ii) ..... **[3]**

© OCR 2016

13 **(a)** Write down the gradient of the straight line with equation $y = 3x - 2$.

(a) ..... **[1]**

(b) Find the equation of the straight line that is **perpendicular** to the line in part **(a)** and that passes through the point (6, 2).

(b) ..... **[3]**

14 Multiply out and simplify.

$a\sqrt{3}\left(5\sqrt{3}a^2b - 3ab^2\right)$

..... **[2]**

END OF QUESTION PAPER

OCR
Oxford Cambridge and RSA

Copyright Information

OCR is committed to seeking permission to reproduce all third-party content that it uses in its assessment materials. OCR has attempted to identify and contact all copyright holders whose work is used in this paper. To avoid the issue of disclosure of answer-related information to candidates, all copyright acknowledgements are reproduced in the OCR Copyright Acknowledgements Booklet. This is produced for each series of examinations and is freely available to download from our public website (www.ocr.org.uk) after the live examination series.

If OCR has unwittingly failed to correctly acknowledge or clear any third-party content in this assessment material, OCR will be happy to correct its mistake at the earliest possible opportunity.

For queries or further information please contact the Copyright Team, First Floor, 9 Hills Road, Cambridge CB2 1GE.

OCR is part of the Cambridge Assessment Group; Cambridge Assessment is the brand name of University of Cambridge Local Examinations Syndicate (UCLES), which is itself a department of the University of Cambridge.

© OCR 2016