OCR
Oxford Cambridge and RSA

OXFORD CAMBRIDGE AND RSA EXAMINATIONS

LEVEL 1 FUNCTIONAL SKILLS MATHEMATICS 09865

TASK AND ANSWER BOOKLET

TIME: 1 HOUR 30 MINUTES

INSTRUCTIONS

Fill in all the boxes below. Make sure your personal details are entered correctly. Use **BLOCK LETTERS**.

Your surname or family name

Your first forename (if any)

Your second forename (if any)

Date of birth

Centre name

Centre number

Your OCR candidate number

At the beginning of this booklet you will find tear off Resource Documents. You will need to refer to these documents to complete the tasks.

You will also need:

- a pen with black ink
- a calculator
- a ruler

YOU HAVE 1 HOUR AND 30 MINUTES TO COMPLETE THE THREE TASKS

For each task, make sure that you:

- read the questions carefully before starting
- write your answers in this booklet
- clearly show how your working leads to your answers

2 marks are available in each task when you show you have checked your work.

When you have finished, hand this booklet and all the Resource Documents to the supervisor.

Ofqual Qualification Reference Number: 500/8910/9

FOR EXAMINER USE ONLY		
Question No	**Mark**	**Total**
TASK A		
Q1	/1	
Q2	/3	
Q3	/3	
Q4	/4	
Q5	/7	
Checking	/2	**/20**
TASK B		
Q6	/3	
Q7	/3	
Q8	/8	
Q9	/4	
Checking	/2	**/20**
TASK C		
Q10	/4	
Q11	/6	
Q12	/4	
Q13	/4	
Checking	/2	**/20**
Total	**/60**	

This document consists of 24 pages. Any blank pages are indicated.

 © OCR 2013 Registered Company Number: 3484466

THIS PAGE HAS BEEN LEFT INTENTIONALLY BLANK

© OCR 2013

TASK A – HAPPY HOUR

RESOURCE DOCUMENT 1

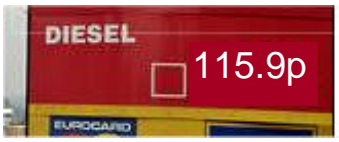

Diesel price for **1 litre**

Change gallons to litres.

Number of gallons → × 4.5 → Number of litres

Change litres to gallons.

Number of Litres → ÷ 4·5 → Number of gallons

Manufacturer's figures for the diesel Sedan

Type of driving	Number of miles driven on one gallon	Number of litres to drive 100 kilometres
Around town (urban)	45	6.3
Motorways and main roads (extra urban)	67.5	4.2
Combined	54	5.2

© OCR 2013

THIS PAGE HAS BEEN LEFT INTENTIONALLY BLANK

© OCR 2013

TASK B – LOFT INSULATION

RESOURCE DOCUMENT 1

- Loft insulation can be laid flat with its edges touching
- Loft insulation can be cut with scissors
- The full depth of loft insulation can be built up in layers

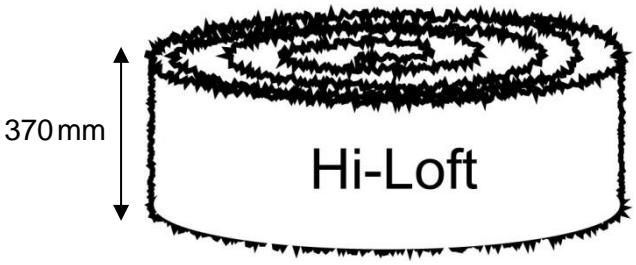

Details of Hi-Loft Roll
370 mm wide
4 m long
200 mm thick
£9.98 per roll

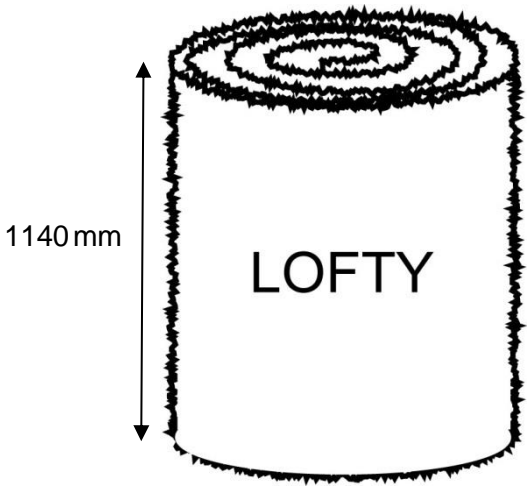

Details of Lofty Roll
1140 mm wide
4 m long
100 mm thick
£6.00 per roll

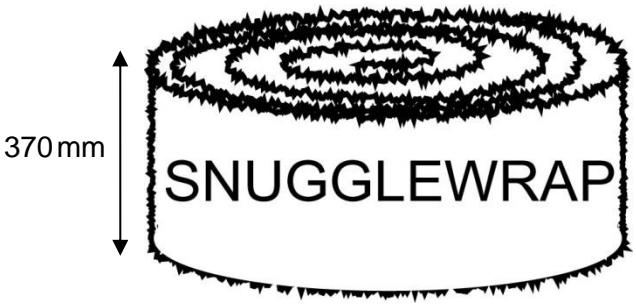

Details of Snugglewrap Roll
370 mm wide
5.3 m long
160 mm thick
£7.50 per roll

Note:		
1000 m	=	1 km
100 cm	=	1 m
10 mm	=	1 cm

© OCR 2013

THIS PAGE HAS BEEN LEFT INTENTIONALLY BLANK

© OCR 2013

TASK C – HOLIDAY MONEY

RESOURCE DOCUMENT 1

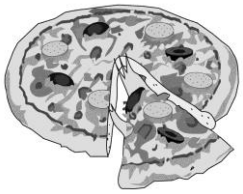

CAFÉ MATTERHORN

MENU

	PRICE (CHF)
DRINKS	
BEER	3.80
COFFEE	2.80
COFFEE WITH MILK	3.80
HOT CHOCOLATE	4.20
APPLE JUICE	3.80
FOOD	
APPLE STRUDEL	7.30
PLUM TART	6.00
ROSTI	5.00
PIZZA	8.50

© OCR 2013

THIS PAGE HAS BEEN LEFT INTENTIONALLY BLANK

© OCR 2013

RESOURCE DOCUMENTS

The Resource Documents on pages **3**, **5** and **7** contain information to help you to answer the tasks in this booklet.

- The resource documents are perforated along the left hand side, so they can be removed from the task and answer booklet.
- Your supervisor will instruct you when to remove the resource documents, before you start the assessment.
- Please fold pages **3**, **5** and **7** along the perforated strip before removing from the task and answer booklet.

© OCR 2013

THIS PAGE HAS BEEN LEFT INTENTIONALLY BLANK

© OCR 2013

TASK AND ANSWER PAGES

Do not turn over this page until you are told to do so by your supervisor.

© OCR 2013

THIS PAGE HAS BEEN LEFT INTENTIONALLY BLANK

© OCR 2013

TASK A – Happy Hour

You will need Task A Resource Document 1

Q1 Geoff drives a Sedan car that uses diesel.
How many miles can he drive his Sedan, around town, on one gallon of diesel?

_____

_____

_____

_____

(1 mark)

Examiner use only (Q1)

Q2 What is the cost of one **gallon** of diesel?

_____

_____

_____

_____

_____

_____

(3 marks)

Examiner use only (Q2)

© OCR 2013

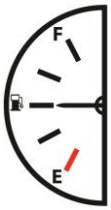

Geoff drives 250 miles around town and uses half a tank of diesel.

Q3 About how many litres of diesel does the tank hold when full?
Explain your answer.

_____

_____

_____

_____

_____

_____

(3 marks)

Examiner use only (Q3)

A local garage has a "Happy Hour" between 12:00 and 13:00, when it sells fuel at "2p off" the price of **each complete** litre.
Geoff lives in the town and 5 km from the garage.

Q4 How many litres of diesel does Geoff use when he drives from home to the garage and back?

_____

_____

_____

_____

_____

_____

(4 marks)

Examiner use only (Q4)

© OCR 2013

Geoff and Tina are talking about the offer.

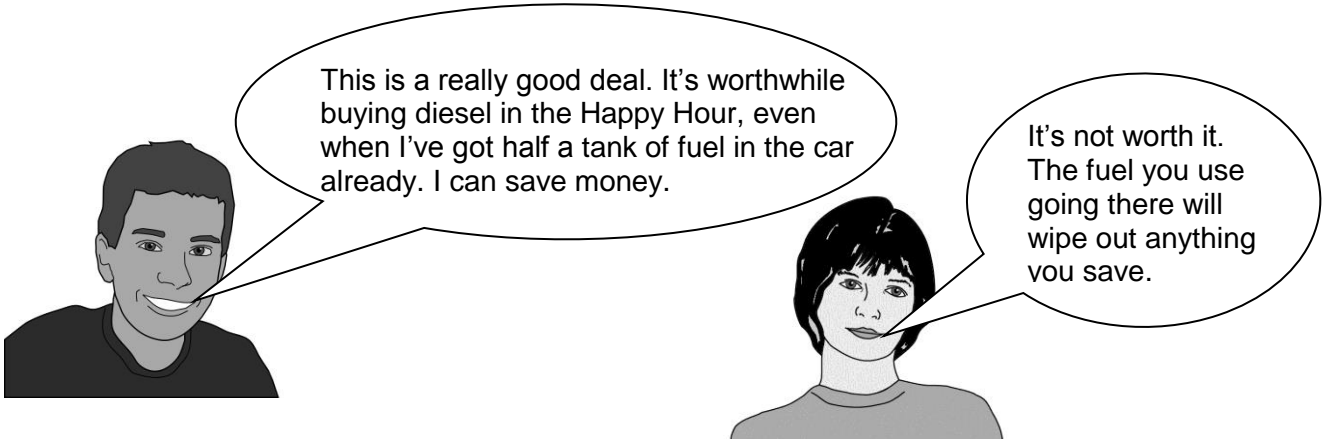

Q5 Who is right?
Show how you decide.

(7 marks)

Examiner use only (Q5)

Question 5 plus 2 Checking marks

Examiner use only

Total marks

Examiner use only (Total)

END OF TASK A

© OCR 2013

TASK B – Loft insulation

You will need Task B Resource Document 1

Jack had this advert posted through his door.

ARE YOU THICK ENOUGH?
Is your loft insulation at least 270 mm thick?
If not – you are losing heat and wasting money!

Jack decides to investigate his loft and measure the existing insulation.
This is what he sees.

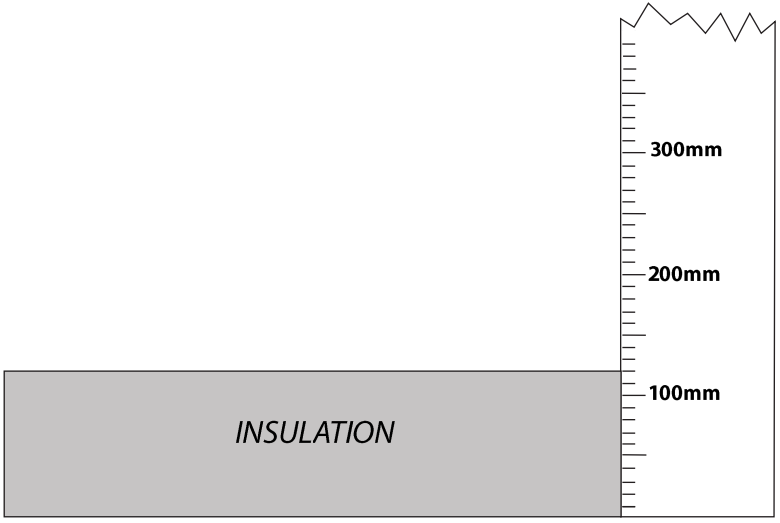

Q6 (a) How thick does the ruler show Jack's loft insulation is?

_____

_____

(1 mark)

© OCR 2013

(b) Why should Jack add extra insulation to his loft? Give a reason for your answer.

_____

_____

_____

_____

(2 marks)

Examiner use only (Q6)

Jack measures his loft and draws this sketch.

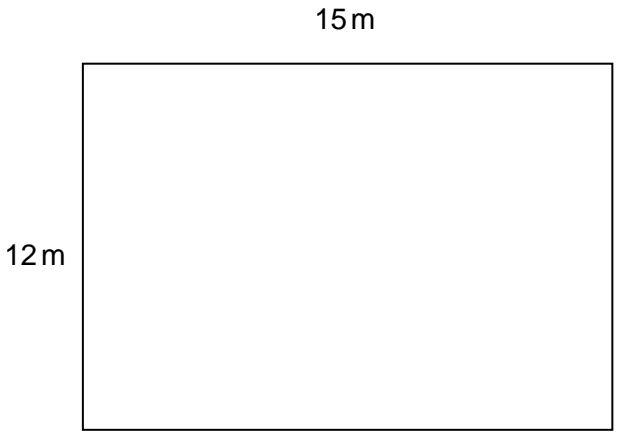

Q7 What is the area of Jack's loft?
Give the units of your answer.

_____

_____

_____

_____

_____

_____

(3 marks)

Examiner use only (Q7)

© OCR 2013

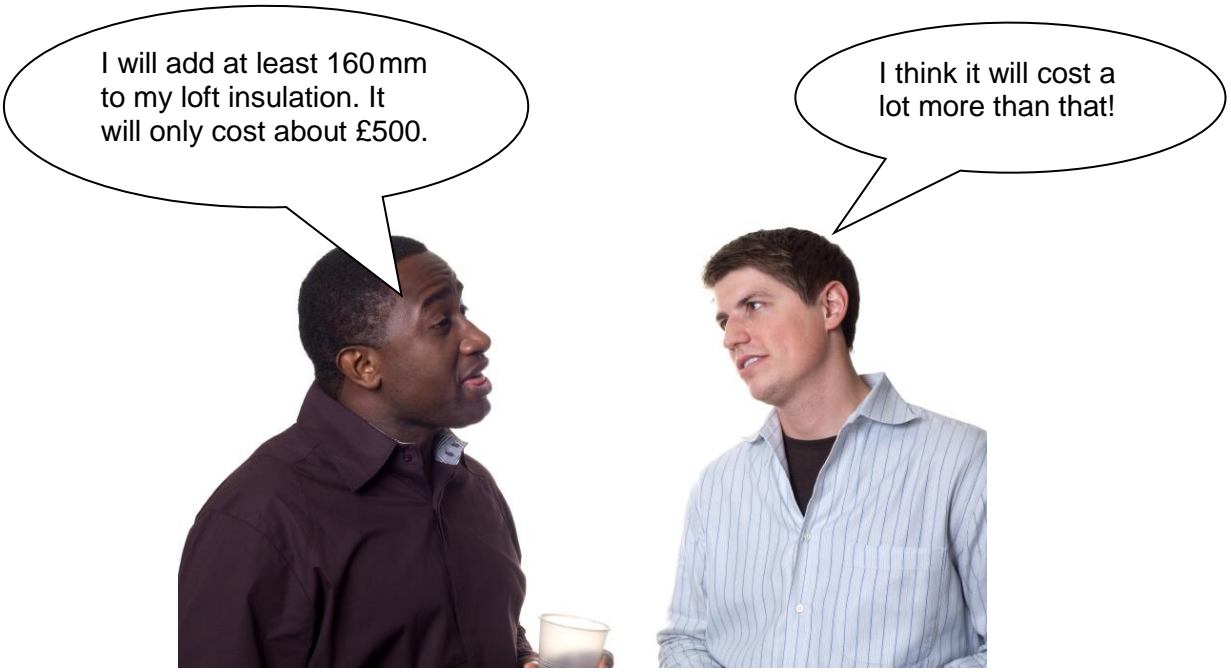

Jack decides to lay some extra insulation in his loft and talks to his friend Phil.

Jack looks on the internet to find out the price of insulation.

Q8 **(a)** Show that Jack's extra insulation will cost about £690 if he chooses Snugglewrap.

_____

_____

_____

_____

_____

_____

_____

_____

_____

_____

(5 marks)

© OCR 2013

(b) Jack does not want to pay this much for his extra insulation.
Explain whether using Hi-Loft or Lofty will give him a better deal.

_____

_____

_____

_____

_____

_____

(3 marks)

Examiner use only (Q8)

Jack insulates his loft and in the next year he saves £170 on his heating bill.

Q9 After how many years will Jack's savings on his heating bill cover the cost of the extra insulation?

Explain your answer.

_____

_____

_____

_____

_____

_____

_____

_____

(4 marks)

Examiner use only (Q9)

Question 9 plus 2 Checking marks

Examiner use only (Checking)

Total marks

Examiner use only (Total)

END OF TASK B

© OCR 2013

TASK C – HOLIDAY MONEY

You will need Task C Resource Document 1

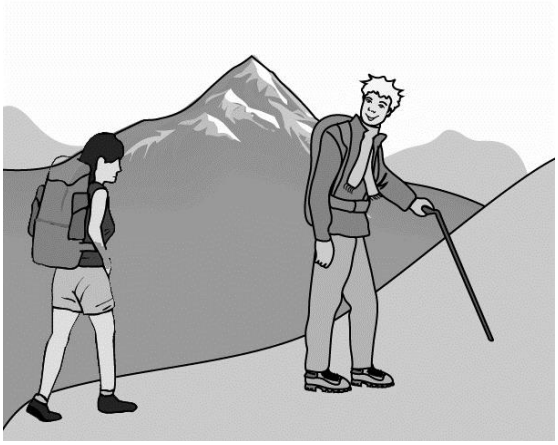

Paul is on holiday in Switzerland where the money used is Swiss francs (CHF).

Paul has changed £100 into 155 CHF.

Q10 (a) How many Swiss francs (CHF) did he get for each £1?

_____

_____

_____

(2 marks)

Paul and his friends look at a menu in a café.

(b) What is the range of prices on the menu?

_____

_____

_____

(2 marks)

Examiner use only (Q10)

© OCR 2013

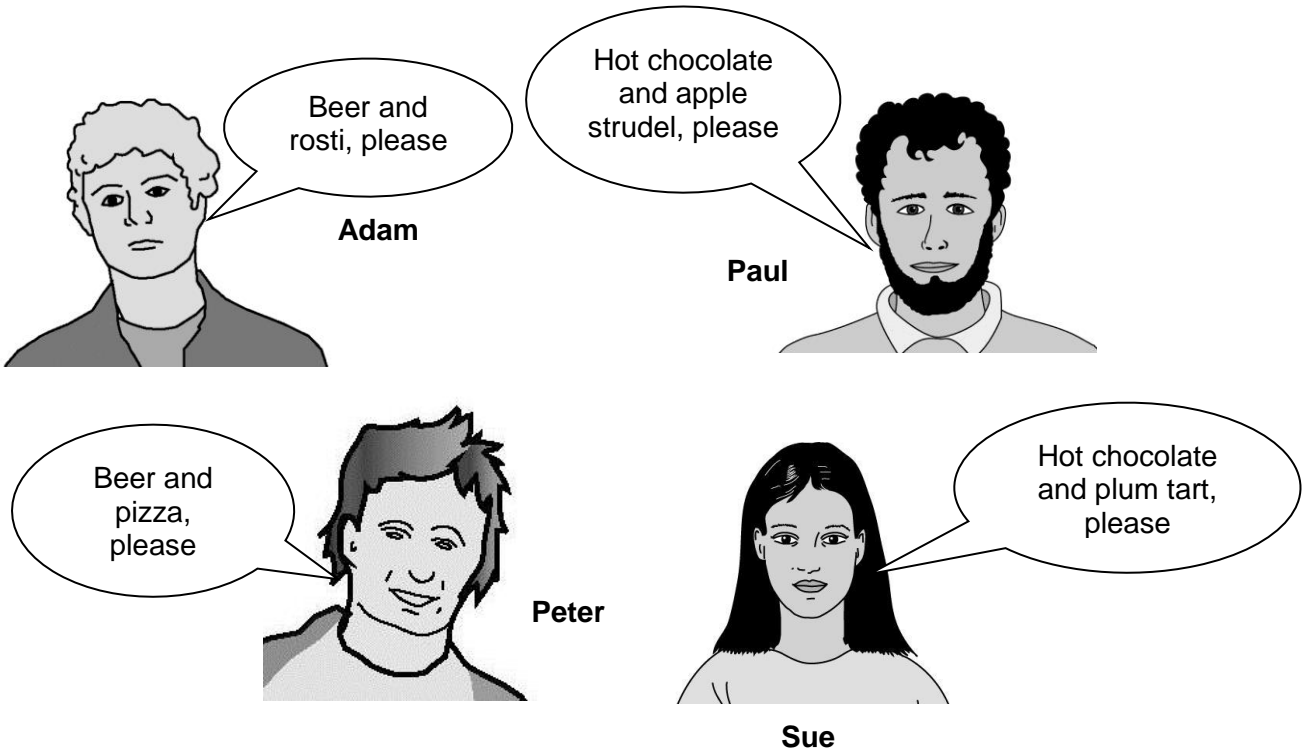

Paul is on holiday, in Switzerland with some friends who all place an order.

Paul has a 50 CHF note so he pays the bill for everyone.

Q11 How much change will Paul receive?

_____

_____

_____

_____

_____

_____

_____

_____

_____

_____

_____

_____

(6 marks)

Examiner use only (Q11)

© OCR 2013

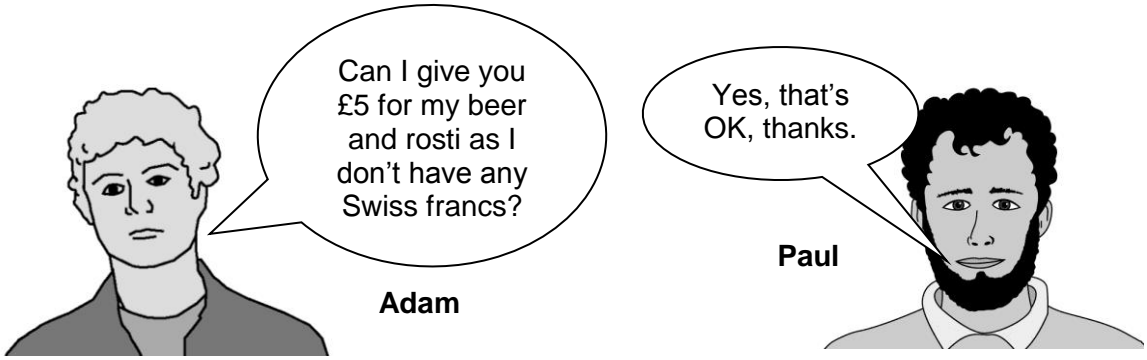

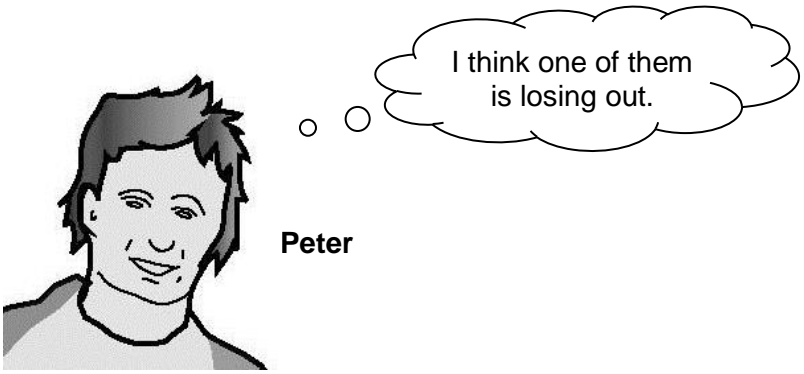

Adam wants to give Paul £5.

Q12 Show who is losing out.

_____

_____

_____

_____

_____

_____

_____

_____

(4 marks)

Examiner use only (Q12)

© OCR 2013

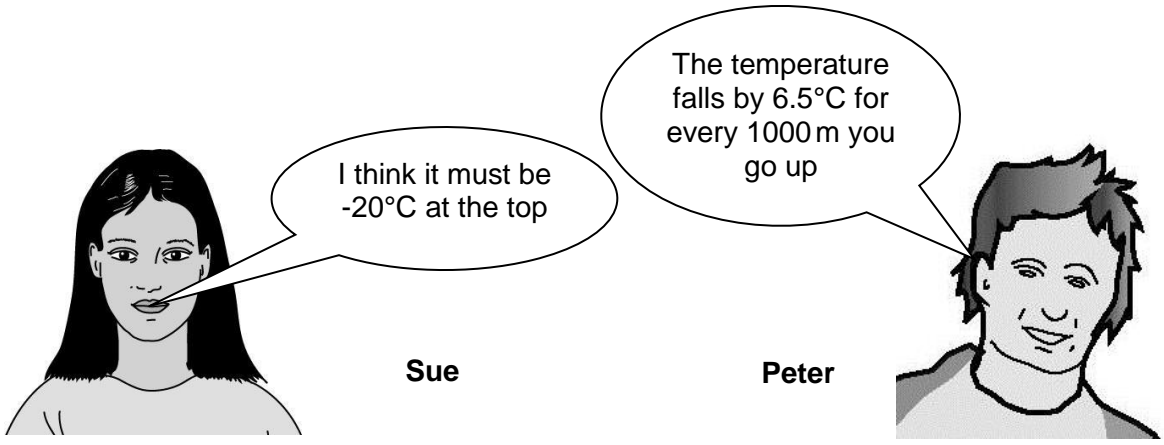

The top of the mountain is 4478 m above sea level and covered in snow.

The café is 3089 m above sea level.

A thermometer shows that it is 6°C outside the cafe.

Sue wonders what the temperature is on top of the mountain.

Q13 Explain why Sue is wrong.

_____

_____

_____

_____

_____

_____

_____

_____

(4 marks)

Examiner use only (Q13)

Question 13 plus 2 Checking marks

Examiner use only (Checking)

Total marks

Examiner use only (Total)

END OF TASK C

© OCR 2013

OCR
Oxford Cambridge and RSA

Copyright Information:

OCR is committed to seeking permission to reproduce all third-party content that it uses in its assessment materials. OCR has attempted to identify and contact all copyright holders whose work is used in this paper. To avoid the issue of disclosure of answer-related information to candidates, all copyright acknowledgements are reproduced in the OCR Copyright Acknowledgements Booklet. This is produced for each series of examinations and is freely available to download from our public website (www.ocr.org.uk) after the live examination series.
If OCR has unwittingly failed to correctly acknowledge or clear any third-party content in this assessment material OCR will be happy to correct its mistake at the earliest possible opportunity.
For queries or further information please contact the Copyright Team, First Floor, 9 Hills Road, Cambridge CB2 1GE.
OCR is part of the Cambridge Assessment Group. Cambridge Assessment is the brand name of University of Cambridge Local Examinations Syndicate (UCLES), which is itself a department of the University of Cambridge.

Oxford Cambridge and RSA Examinations is a Company Limited by Guarantee
Registered in England
Registered Office: 1 Hills Road, Cambridge, CB1 2EU
Registered Company Number: 3484466
OCR is an exempt Charity

© OCR 2013