OCR
Oxford Cambridge and RSA

Monday 5 June 2017 – Afternoon

A2 GCE GEOGRAPHY

F763/01/I Global Issues

INSERT

Duration: 2 hours 30 minutes

INFORMATION FOR CANDIDATES

- This document consists of **8** pages. Any blank pages are indicated.

INSTRUCTION TO EXAMS OFFICER/INVIGILATOR

- Do not send this Insert for marking; it should be retained in the centre or recycled. Please contact OCR Copyright should you wish to re-use this document.

© OCR 2017 [L/500/8458]
DC (NF/SW) 139341/2
OCR is an exempt Charity

Earth hazards

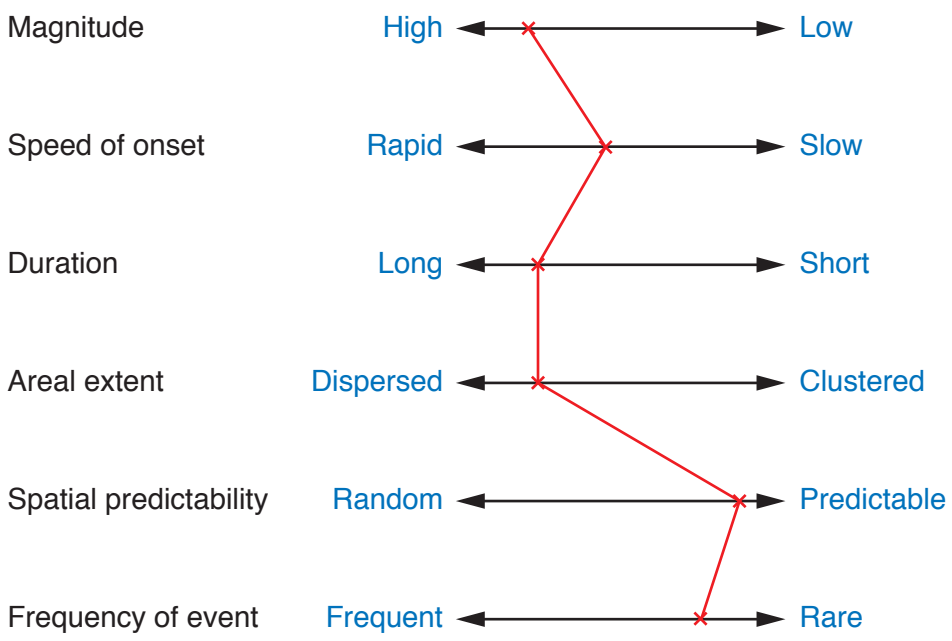

Fig. 1

Hazard profile diagram of a major volcanic eruption at a destructive plate boundary

© OCR 2017

Ecosystems and environments under threat

Fig. 2

An extract adapted from a text on ecosystems and environments under threat

The rise in the human population to about 7.5 billion in 2017 has been accompanied by a rise in living standards based on technological development. As a consequence, impacts from human activities on ecosystems and environments have increased. Eventually, such impacts can lead to a 'tipping point' beyond which the ecosystem or environment becomes unstable and is unlikely to recover naturally.

Climatic hazards

Fig. 3

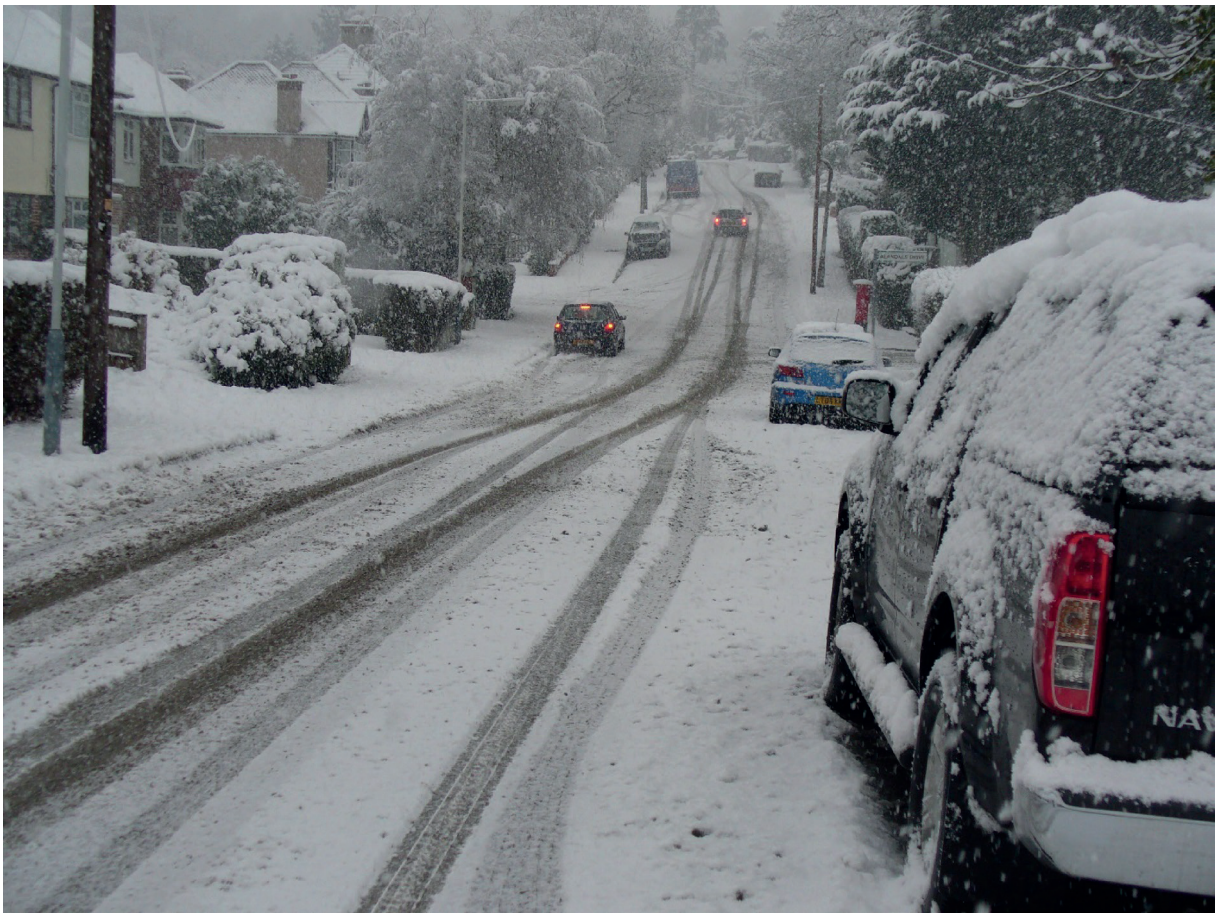

Heavy snowfall in north-west London, 2010

Population and resources

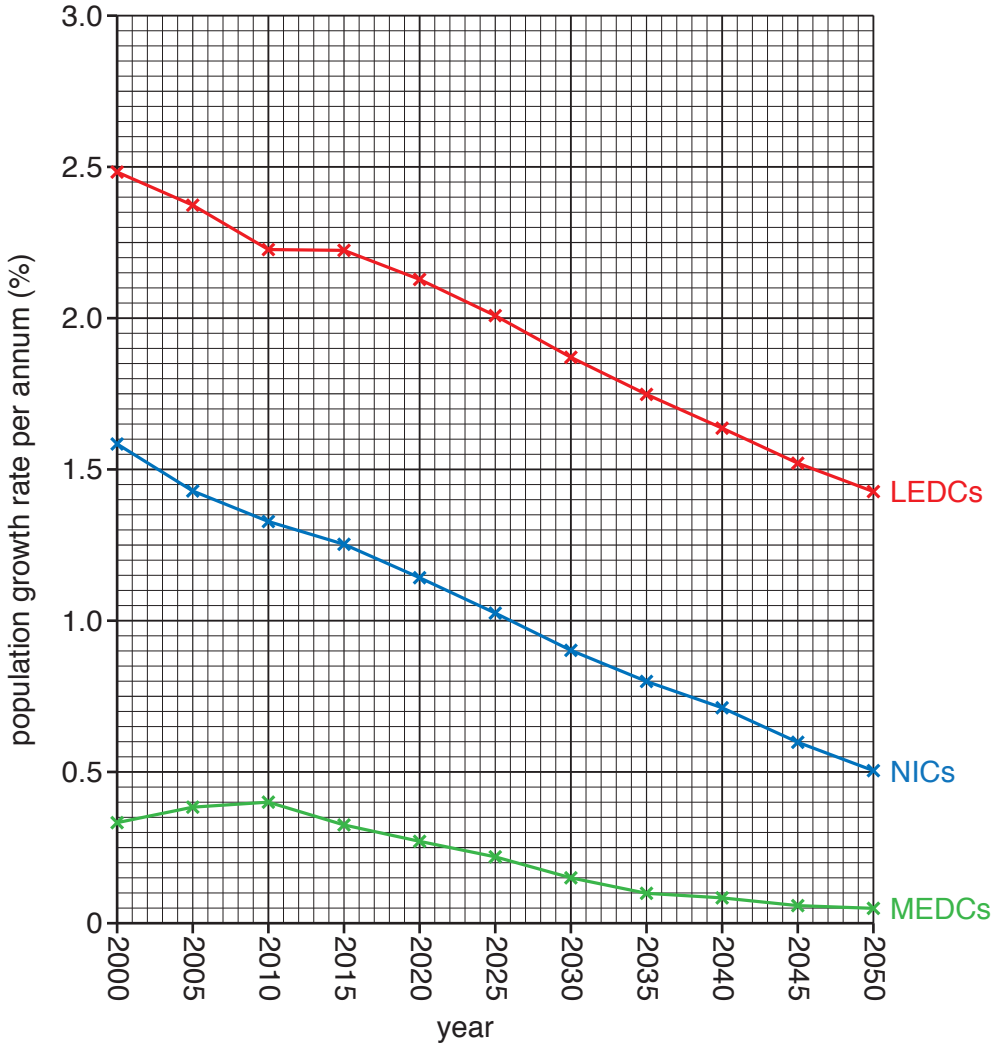

Fig. 4

Population growth rates for three groups of countries 2000–2050

Key

LEDCs = Less economically developing countries e.g. Chad, Vietnam

NICs = Newly industrialising countries e.g. China, Indonesia

MEDCs = More economically developing countries e.g. Denmark, USA

Globalisation

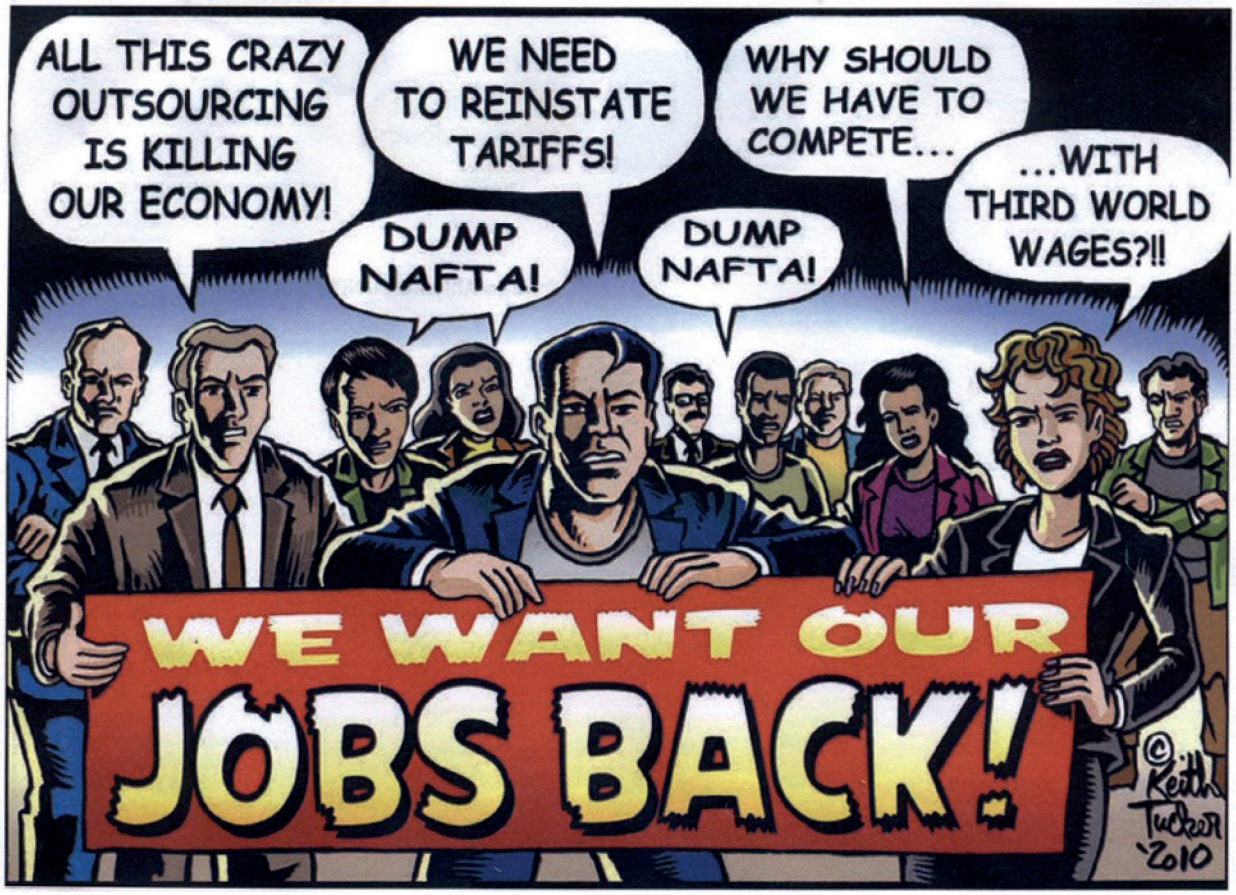

Fig. 5

A cartoon about some peoples' attitudes towards the USA's membership of the North American Free Trade Association (NAFTA) trade bloc.

NAFTA members are Canada, Mexico and USA.

© OCR 2017

Development and inequalities

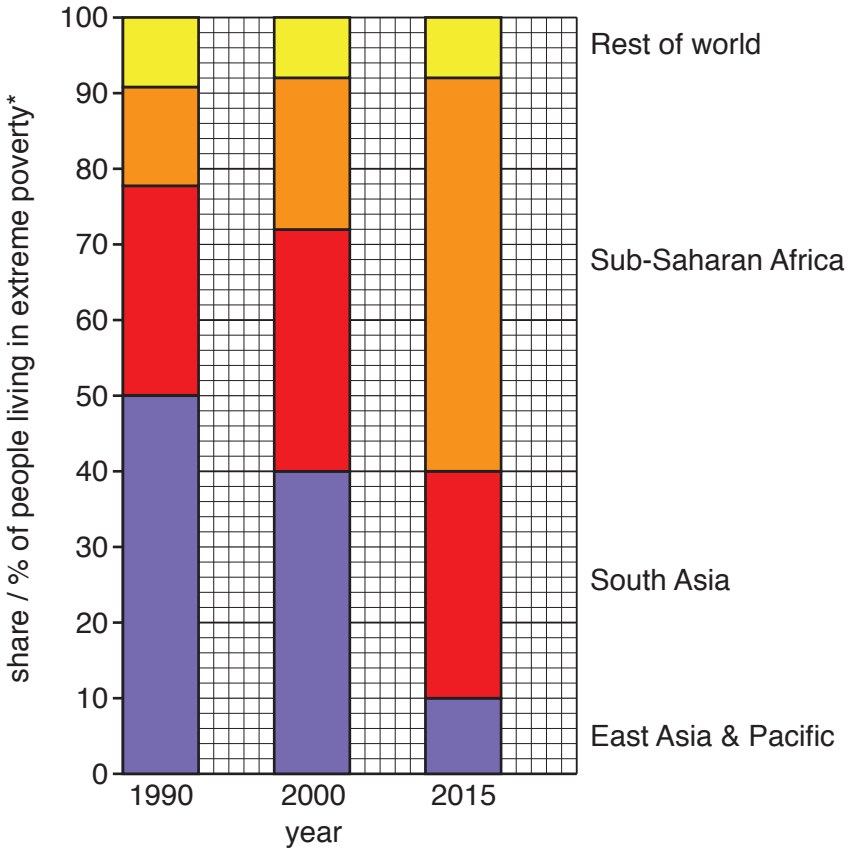

Fig. 6

Share of people living in extreme poverty by world region, 1990, 2000 and 2015

* % of global population living on less than US$1.90 ppp (purchasing power parity) per day.

© OCR 2017

OCR
Oxford Cambridge and RSA

Copyright Information

OCR is committed to seeking permission to reproduce all third-party content that it uses in its assessment materials. OCR has attempted to identify and contact all copyright holders whose work is used in this paper. To avoid the issue of disclosure of answer-related information to candidates, all copyright acknowledgements are reproduced in the OCR Copyright Acknowledgements Booklet. This is produced for each series of examinations and is freely available to download from our public website (www.ocr.org.uk) after the live examination series.

If OCR has unwittingly failed to correctly acknowledge or clear any third-party content in this assessment material, OCR will be happy to correct its mistake at the earliest possible opportunity.

For queries or further information please contact the Copyright Team, First Floor, 9 Hills Road, Cambridge CB2 1GE.

OCR is part of the Cambridge Assessment Group; Cambridge Assessment is the brand name of University of Cambridge Local Examinations Syndicate (UCLES), which is itself a department of the University of Cambridge.

© OCR 2017